Name_____ Class_____

| Name | Number of sides | Inside angle in degrees |
|---|---|---|
| equilateral triangle 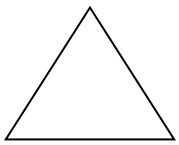 | | |
| square 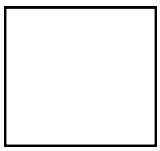 | | |
| regular pentagon 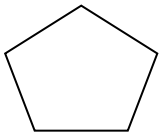 | | |
| regular hexagon 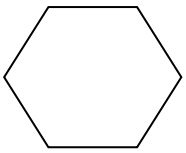 | | |
| regular heptagon 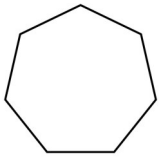 | | |
| regular octagon 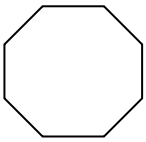 | | |
| regular nonagon 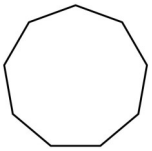 | | |
| regular decagon 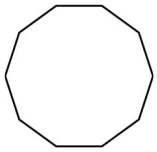 | | |
| regular undecagon | | |
| regular dodecagon | | |

Regular = All angles are same size All sides are same length